for more past questrions, corrections and notes, download the app "kawlo" on playstore or visit http://www.gcerevision.com

GENERAL CERTIFICATE OF EDUCATION (GCE) BOARD

General Certificate of Education Examination

Geography 2
0550

JUNE 2021 **ORDINARY LEVEL**

Subject Title	**Geography**
Paper No.	**Paper 2**
Subject Code No.	**0550**

gcerevision.com

Two and a Half (2½) hours

Answer FOUR Questions choosing ONE from each section.

Questions ONE carries 30 marks. All the other Questions carry 20 marks each.

Each question that is sub-divided has the sub marks in brackets.

In questions involving calculations, all steps of the working MUST be shown.

If an outline MAP and/or GRAPH are used, they must be tied inside your answer booklet, Opposite the written part of the answer.

NB-ONLY THE FIRST FOUR QUESTIONS ANSWERED WILL BE MARKED

You are reminded of the necessity for good English and orderly presentation in your answers.

http://www.gcerevision.com

©2021GCEB

for more past questrions, corrections and notes, download the app "kawlo" on playstore or visit http://www.gcerevision.com
gcerevision.com

gcerevision.com
for more past questrions, corrections and notes, download the app "kawlo" on playstore or visit http://www.gcerevision.com

SECTION A
MAP WORK

This question constitutes 33.3% of the marks in the paper and 21.5% of the marks for the whole subject. You are advised to spend about One Hour on this question.

---

1. Study the Ordnance Survey Map Extract of Waddington, (1; 50000) and answer the following questions:

(a) (i) Describe the nature of the landscape in grid square **9658**. **(2 marks)**

(ii)state:

- Four human features found in grid reference **9856.**
- The height of the highest point in square **9760.** **(4+2= 6 marks)**

(b) On a graph paper, draw a cross section along northing **60** from **940600 to 020600** and annotate:

(i) A 15 trunk road,

(ii) railway cutting,

(iii) river Brant ,

(iv) electricity transmission line.

Give the section an appropriate title and vertical scale of **1 cm: 20m** **(8 marks)**

(c) (i) State the direction of the church in Coleby **(975607)** from the church in Harmston **(975624)** **(2 marks)**

(ii) Calculate the distance along the electricity transmission lines from **(962598) to 991597)** **(2 marks)**

(d) (i) Compare the settlement of Waddington and Leadenham under the headings: size, shape and functions. **(2+2+2=6 marks)**

(ii) Comment on the distribution of woodland in the map. **(4 marks)**

(Total 30 marks)

SECTION B
PHYSICAL GEOGRAPHY

2. (a) Distinguish between weather and climate. **(3 marks)**

(b) (i) Name **ONE** erosional and **ONE** depositional feature from each of the following areas:

Coast land, river valley and hot desert. **(4 marks)**

(ii) Draw **ONE** erosional and **ONE** depositional feature, from the features named. **(4 marks)**

(c) Outline the pressure and wind belts of the globe using a well annotated diagram **(4 marks)**

(d) Name **TWO** human causes of global warming **(2 marks)**

(e) What **THREE** ways can be used by man to stay safely in areas affected by earthquake hazards? **(3 marks)**

(Total 20 marks)

for more past questrions, corrections and notes, download the app "kawlo" on playstore or visit http://www.gcerevision.com
gcerevision.com

gcerevision.com
for more past questrions, corrections and notes, download the app "kawlo" on playstore or visit http://www.gcerevision.com

3. (a) Differentiate between physical and chemical weathering. **(4 marks)**

(b) Study the table below that shows temperature and rainfall:

Months	J	F	M	A	M	J	J	A	S	O	N	D
Temperature (°C)	28	29	30	29	28	29	26	24	27	26	29	29
Rainfall (mm)	21	49	127	174	105	308	431	600	462	568	119	18

(i) Name the instruments used to obtain the information on the table. **(2 marks)**

(ii) Using a **graph paper**, plot the temperature and rainfall graph 9climograph) for the weather station. **(5 marks)**

(c) "**Volcanic areas have many problems yet many people are attracted to settle there.**" Briefly explain this situation. **(6 marks)**

(d) Name **THREE** stores and **THREE** outputs in the hydrological cycle. **(3 marks)**

(Total 20 marks)

SECTION C

HUMAN GEOGRAPHY

4. (a) State four similarities between plantation farming and extensive mechanized farming. (4 marks)

(b) Describe **THREE** problems facing fish and forest resources in the world today. **(3 + 3= 6 marks)**

(c) Account for the growth of many urban centres in the world since the 1950s. **(4 marks)**

(d) Explain, using **THREE** reasons, why many manufacturing industries are few in Developing Countries. **(6 marks)**

(Total 20 marks)

5. (a) Match the following problems in column **ONE** with the corresponding solution that is appropriate in column **TWO**.

	Problems		Solutions
i	Disused factory buildings	A	Encouraging the informal sector
ii	Water supply shortage	B	Development of business parks
iii	Pollution of the air	C	Building of more new roads
iv	Unemployment	D	Building more new reservoirs
v	Traffic congestion	E	Improve security and discourage rural-urban migration
vi	Crime and Vandalism	F	Education and fines for more than allowed emission

(6 marks)

(b) (i) Briefly describe **TWO** ways by which industrial growth brings about global warming. **(5 marks)**

(ii) Study the table and answer the questions that follow:

Age(Years)	Country A	Country B
0-15	58%	15%
16-64	38%	63%
65+	4%	22%

Which of these is an Advanced Industrialized Country (AIC)? Give **TWO** reasons. **(5 marks)**

(c) Outline **TWO** problems and **TWO** solutions of road transport development in Least Industrialized Countries (LICs). **(4 marks)**

(Total 20 marks)

for more past questrions, corrections and notes, download the app "kawlo" on playstore or visit http://www.gcerevision.com
gcerevision.com

gcerevision.com
for more past questrions, corrections and notes, download the app "kawlo" on playstore or visit http://www.gcerevision.com

SECTION D

CAMEROON GEOGRAPHY

6. (a) Locate and name the following information on the outline map of Cameroon provided:

The Equatorial forest zone; river Chari; Cameroon mountain; the Congo basin; the Chad-Cameroon pipeline; one Industrial region **(7 marks)**

(b) Describe the climatic characteristics of the equatorial region of Cameroon under **rainfall** and **temperature.** **(3 +3 = 6 marks)**

(c) (i) Describe **TWO** reasons why livestock rearing is highly carried out in the northern parts of Cameroon. **(4 marks)**

(ii) Suggest **TWO** reasons why the Government of Cameroon considers the informal sector important to the economy. **(3 marks)**

(Total = 20 marks)

---

7. (a) On the outline map of Cameroon provided, locate and name the position of:

(i) Bamenda and Buea;

(ii) One area of sparse population;

(iii) A forest reserve;

(iv) One international airport;

(v) One area where mining of petroleum (oil) takes place. **(6marks)**

(b) Give **TWO** reasons for the low population density in the region marked in **a (ii)**. **(3 marks)**

(c) (i) Describe **TWO** problems common to Cameroon towns today.

(ii) State the attempts made by government to solve these problems. **(3 + 2 = 5 marks)**

(d) **"Cameroon will become an emergent state by the year 2035"**. How is the Government of Cameroon preparing for this in the following sectors?

(i) Manufacturing industries (ii) Energy (iii) Minerals

(2+2+2=6 marks)

(Total 20 marks)

---

for more past questrions, corrections and notes, download the app "kawlo" on playstore or visit http://www.gcerevision.com
gcerevision.com

gcerevision.com
for more past questrions, corrections and notes, download the app "kawlo" on playstore or visit http://www.gcerevision.com

2021/0550/2B

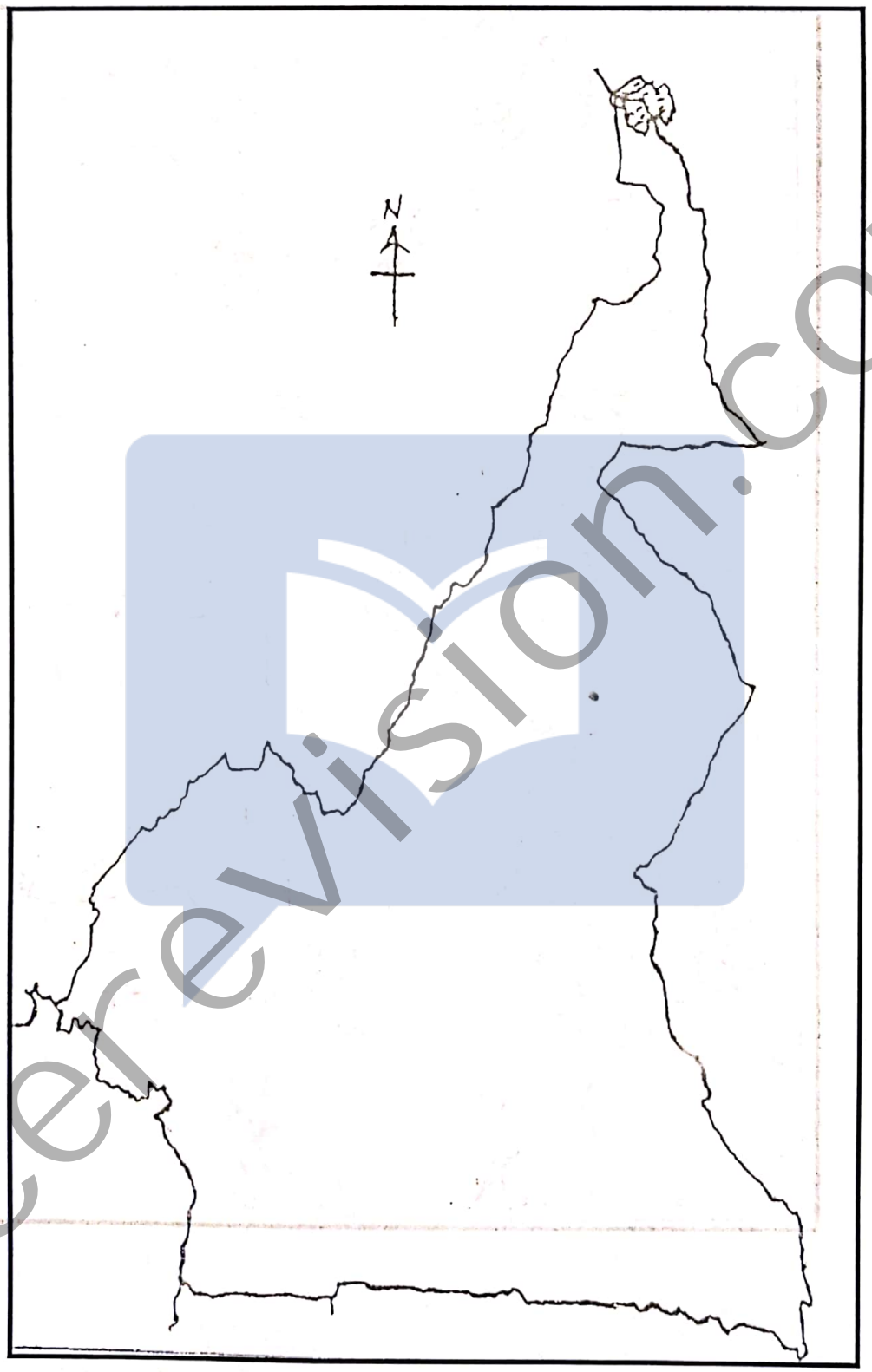

gcerevision.com

for more past questrions, corrections and notes, download the app "kawlo" on playstore or visit http://www.gcerevision.com

gcerevision.com

gcerevision.com
for more past questrions, corrections and notes, download the app "kawlo" on playstore or visit http://www.gcerevision.com

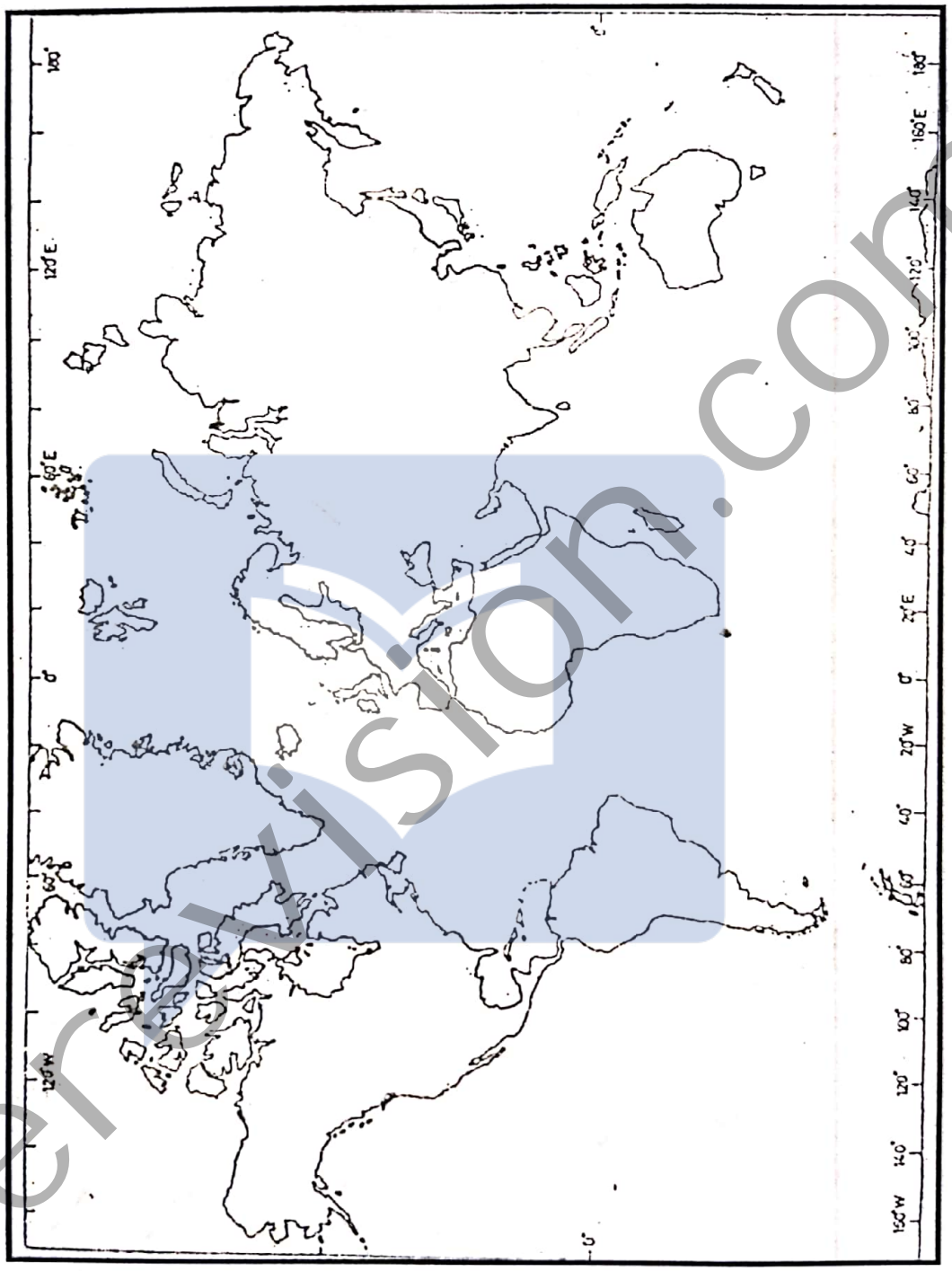

2021/0550/2B

gcerevision.com
for more past questrions, corrections and notes, download the app "kawlo" on playstore or visit http://www.gcerevision.com
gcerevision.com

gcerevision.com

1:50 000 Second Series Map
CONVENTIONAL SIGNS

WADDINGTON

Each box should contain a colour;

ROADS AND PATHS
Not necessarily rights of way

Junction number; Service area; Elevated

- Motorway (dual carriageway)
- Motorway under construction
- Unfenced; Foot bridge; Trunk road (A 40 (T))
- Dual carriageway; Main road
- Main road under construction
- Secondary road (B 284)
- Narrow road with passing places (A 855; Bridge; B 885)
- Road generally more than 4m wide
- Road generally less than 4m wide
- Other road, drive or track
- Path
- Gradient 1 in 5 and steeper; 1 in 7 to 1 in 5
- Gates; Road tunnel
- Ferry P; Ferry V — Ferry (passenger); Ferry (vehicle)

RAILWAYS

- Track multiple or single
- Track narrow gauge
- Freight line, siding or tramway
- Station (a) principal (b) closed to passengers
- Level crossing
- Embankment
- Cutting
- Bridges, Foot bridge
- Tunnel
- Viaduct

ROCK FEATURES

outcrop; cliff; scree

PUBLIC RIGHTS OF WAY
(Not applicable to Scotland)

- Footpath
- Bridleway
- Public paths
- Road used as a public path
- Byway open to all traffic

Public rights of way indicated by these symbols have been derived from Definitive Maps as amended by later enactments or instruments held by Ordnance Survey on 1st July 1980 and are shown subject to the limitations imposed by the scale of mapping **The representation on this map of any other road, track or path is no evidence of the existence of a right of way.**

Danger Area — MOD Ranges in the area — Danger! Observe warning notices

HEIGHTS

When standard metric contours are not available the contour interval is 50 ft with values shown to the nearest metre

Contours are at 10 metres vertical interval (50)

144 — Heights are to the nearest metre above mean sea level

Heights shown close to a triangulation pillar refer to the station height at ground level and not necessarily to the summit.
1 metre = 3.2808 feet

15.24 metres = 50 feet

GENERAL FEATURES

- Electricity transmission line (with pylons spaced conventionally)
- Pipe line (arrow indicates direction of flow)
- Buildings (ruin)
- Public buildings (selected)
- Quarry
- Spoil heap, refuse tip or dump
- Coniferous wood
- Non-coniferous wood
- Mixed wood
- Orchard
- Radio or TV mast
- Church or Chapel: with tower; with spire; without tower or spire
- Chimney or tower
- Glasshouse
- Graticule intersections at 5' intervals
- Heliport
- Triangulation pillar
- Windmill with or without sails
- Wind pump
- Park or ornamental grounds

WATER FEATURES

- Marsh or salting
- Lake
- Canal, Lock and towpath
- Canal (dry)
- Aqueduct
- Footbridge
- Normal tidal limit
- Lighthouse (in use and disused)
- Beacon
- Slopes
- Cliff
- Flat rock
- Mud — Low water mark; High water mark
- Sand
- Dunes
- Shingle

ABBREVIATIONS

P	Post office
PH	Public house
MS	Milestone
MP	Milepost
CH	Club house
PC	Public convenience (in rural areas)
TH	Town Hall, Guildhall or equivalent
CG	Coastguard

ANTIQUITIES

- VILLA — Roman
- Castle — Non - Roman
- Battlefield (with date)
- Tumulus
- Position of antiquity which cannot be drawn to scale
- Ancient Monuments and Historic Buildings in the care of the Secretaries of State for the Environment, for Scotland and for Wales and that are open to the public

The revision date of archaeological information varies over the sheet

BOUNDARIES

- National
- London Borough
- District
- County, Region or Islands Area
- National Park or Forest Park

NT / NT — National Trust: always open; opening restricted

NTS (in red or blue) National Trust for Scotland

FC — Forestry Commission

Pedestrians only - observe local signs

TOURIST INFORMATION

- Information Centre
- Selected places of tourist interest
- View point
- Parking
- Picnic site
- Camp site
- Caravan site
- Youth hostel
- Golf course or links
- Bus or coach station
- Public telephone
- Motoring organisation telephone
- Public convenience (in rural areas)

Magnetic North; True North; Grid North — Diagrammatic only

1:50 000
2 centimetres to 1 kilometre (one grid square)

Kilometres: 2 1 0 1 2 3
Miles: 1 0 1 2

1 kilometre = 0.6214 mile — 1 mile = 1.6093 kilometres

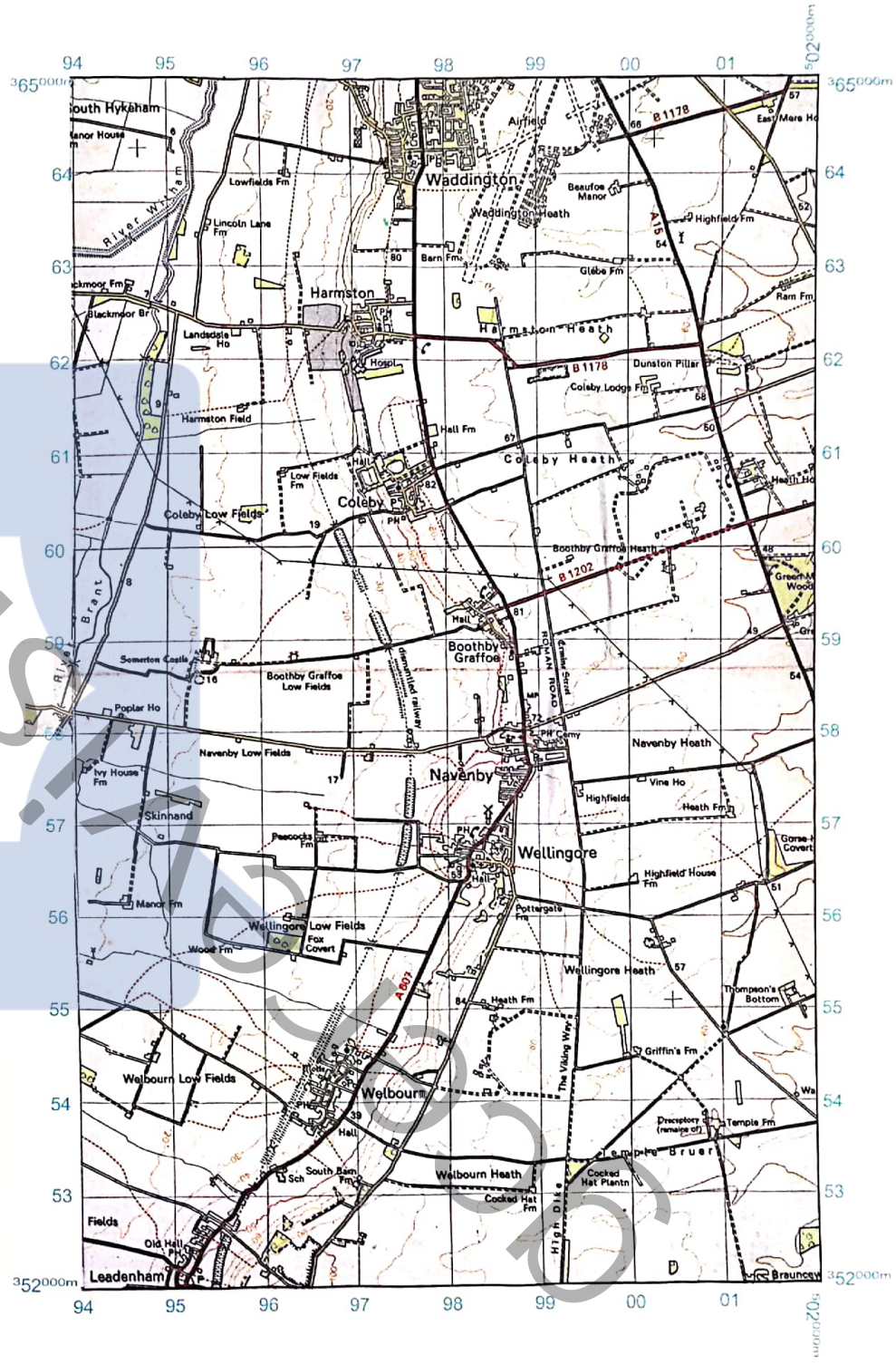
Waddington
Harmston
Coleby
Boothby Graffoe
Navenby
Wellingore
Welbourn
Leadenham
Brauncewell
Airfield
Waddington Heath
Harmston Heath
Coleby Heath
Navenby Heath
Wellingore Heath
Welbourn Heath
Coleby Low Fields
Boothby Graffoe Low Fields
Navenby Low Fields
Wellingore Low Fields
Welbourn Low Fields
Lowfields Fm
Lincoln Lane Fm
Blackmoor Fm
Blackmoor Br
Landsdale Ho
Harmston Field
Hall Fm
Low Fields Fm
Somerton Castle
Poplar Ho
Ivy House Fm
Skinnand
Manor Fm
Wood Fm
Peacocks Fm
Barn Fm
Beaufoe Manor
Highfields Fm
Glebe Fm
Ram Fm
Dunston Pillar
Colsby Lodge Fm
Boothby Graffoe Heath
Highfields
Vine Ho
Heath Fm
Highfield House Fm
Pottergate Fm
Heath Fm
Griffin's Fm
Thompson's Bottom
Temple Fm
Temple Bruer
Cocked Hat Plantn
Cocked Hat Fm
South Barn Fm
Old Hall
Fields
River Witham
River Brant
Roman Road
Grantham Sewer
The Viking Way
High Dike
A 607
B 1178
B 1202
A 15
East Mere Ho
South Hykeham
Manor House
Hospl
Sch
Hall
PH
Ferry
Green Wood
Gorse Covert
Fox Covert
Motte
Discoptory (remains of)
Tumuli
Pond
Mill
Weir
Sluice
Bridge
Footbridge
Ford
Spring
Well
Sand Pit
Gravel Pit
Quarry
Cliff
Scree
Rock
Marsh
Reed Bed
Wood
Coniferous Wood
Orchard
Park
Golf Course
Cricket Ground
Tennis Court
Sports Ground
Allotments
Cemetery
Pylon
Electricity Substation
Radio Mast
Chimney
Tank
Tower
Mast
Windmill
Wind Pump
Water Tower
Sewage Works
Refuse Tip
Spoil Heap
Quarry
Pit
Mine
Level Crossing
Station
Viaduct
Tunnel
Cutting
Embankment
Footbridge
Bridge
Ford
Weir
Sluice